Name _____ Date _____

1.

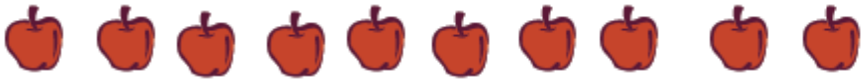

Circle groups of two apples.

There are _____ groups of two apples.

2.

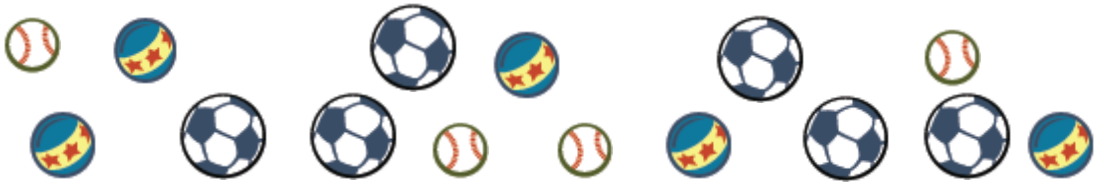

Circle groups of three balls.

There are _____ groups of three balls.

3.

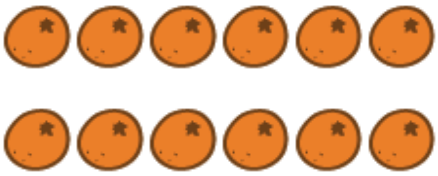

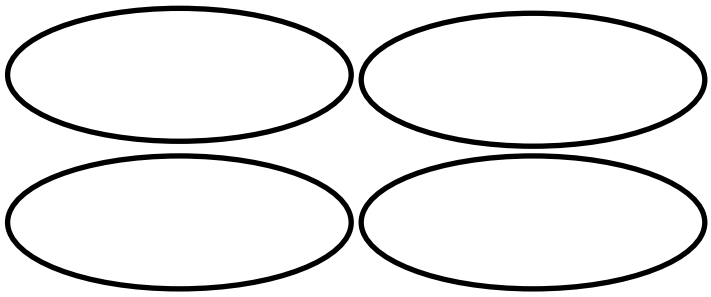

Redraw the 12 oranges into 4 equal groups.

4 groups of _____ oranges

4.

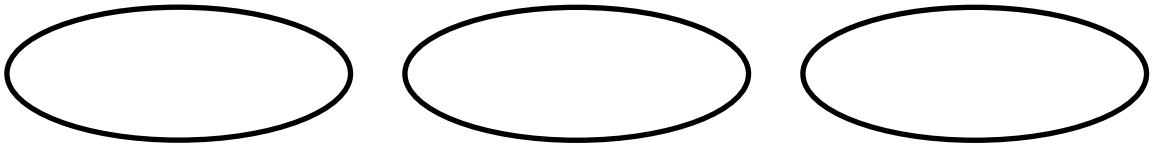

Redraw the 12 oranges into 3 equal groups.

3 groups of _____ oranges

This work is derived from Eureka Math ™ and licensed by Great Minds. ©2015-Great Minds. eureka math.org
This file derived from G2-M6-TE-1.3.0-06.2015
This work is licensed under a Creative Commons Attribution-NonCommercial-ShareAlike 3.0 Unported License.

5.

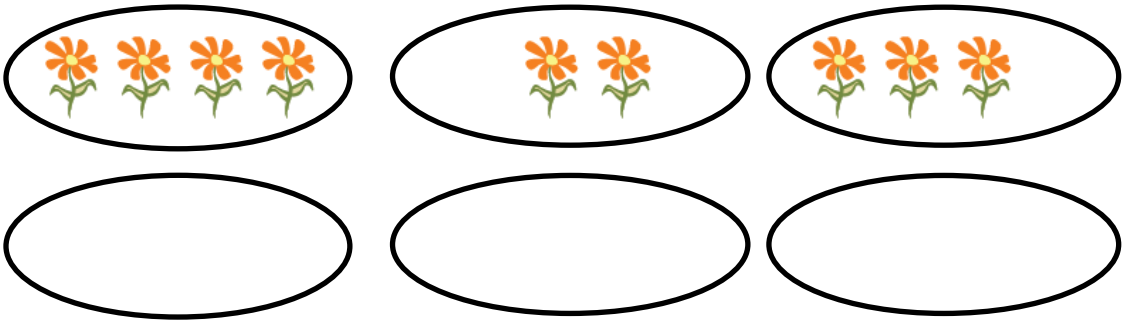

Redraw the flowers to make each of the 3 groups have an equal number.

3 groups of _____ flowers = _____ flowers.

6.

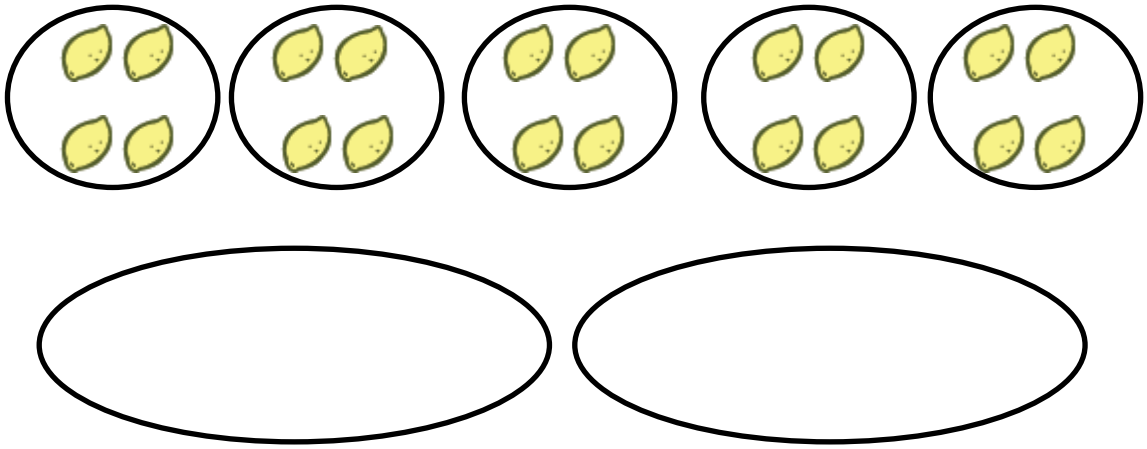

Redraw the lemons to make 2 equal size groups.

2 groups of _____ lemons = _____ lemons.

This work is derived from Eureka Math ™ and licensed by Great Minds. ©2015-Great Minds. eureka math.org
This file derived from G2-M6-TE-1.3.0-06.2015
This work is licensed under a Creative Commons Attribution-NonCommercial-ShareAlike 3.0 Unported License.

Name _____ Date _____

1.

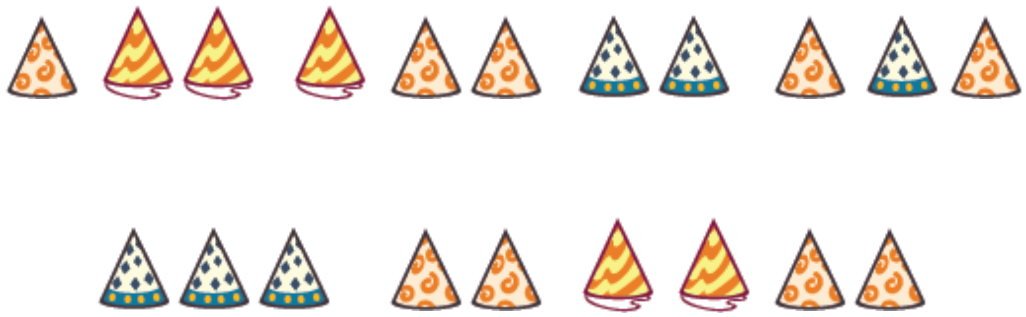

Circle groups of 4 hats.

2.

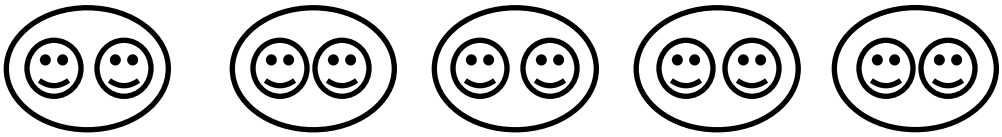

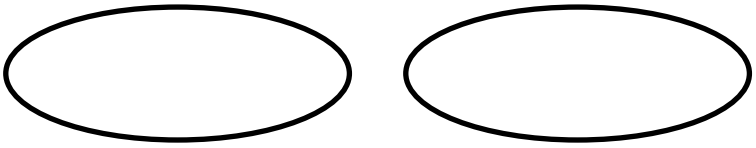

Redraw the smiley faces into 2 equal groups.

2 groups of _____ = _____.

This work is derived from Eureka Math ™ and licensed by Great Minds. ©2015-Great Minds. eureka math.org
This file derived from G2-M6-TE-1.3.0-06.2015
This work is licensed under a Creative Commons Attribution-NonCommercial-ShareAlike 3.0 Unported License.